FORMAS GEOMÉTRICAS

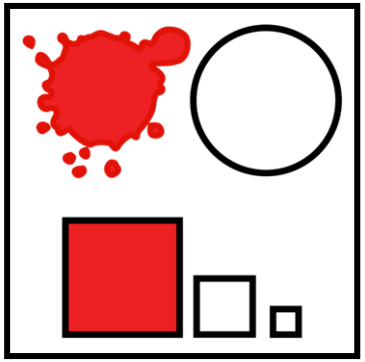

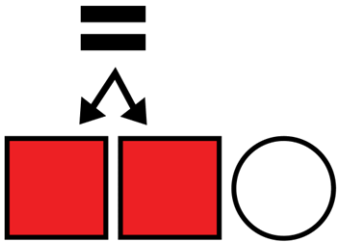	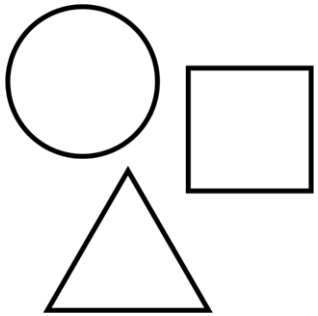	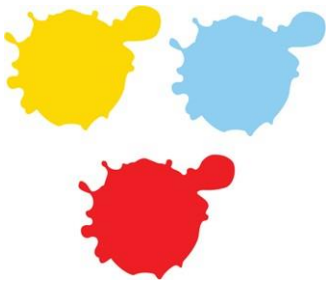
IGUALA	**FORMA**	**COLOR**

CC BY SA

VELCRO PICTOGRAMAS FORMAS

VELCRO PICTOGRAMAS FORMAS

VELCRO PICTOGRAMAS FORMAS

VELCRO DE REFERENCIA

VELCRO DE REFERENCIA

VELCRO DE REFERENCIA

VELCRO

VELCRO

VELCRO

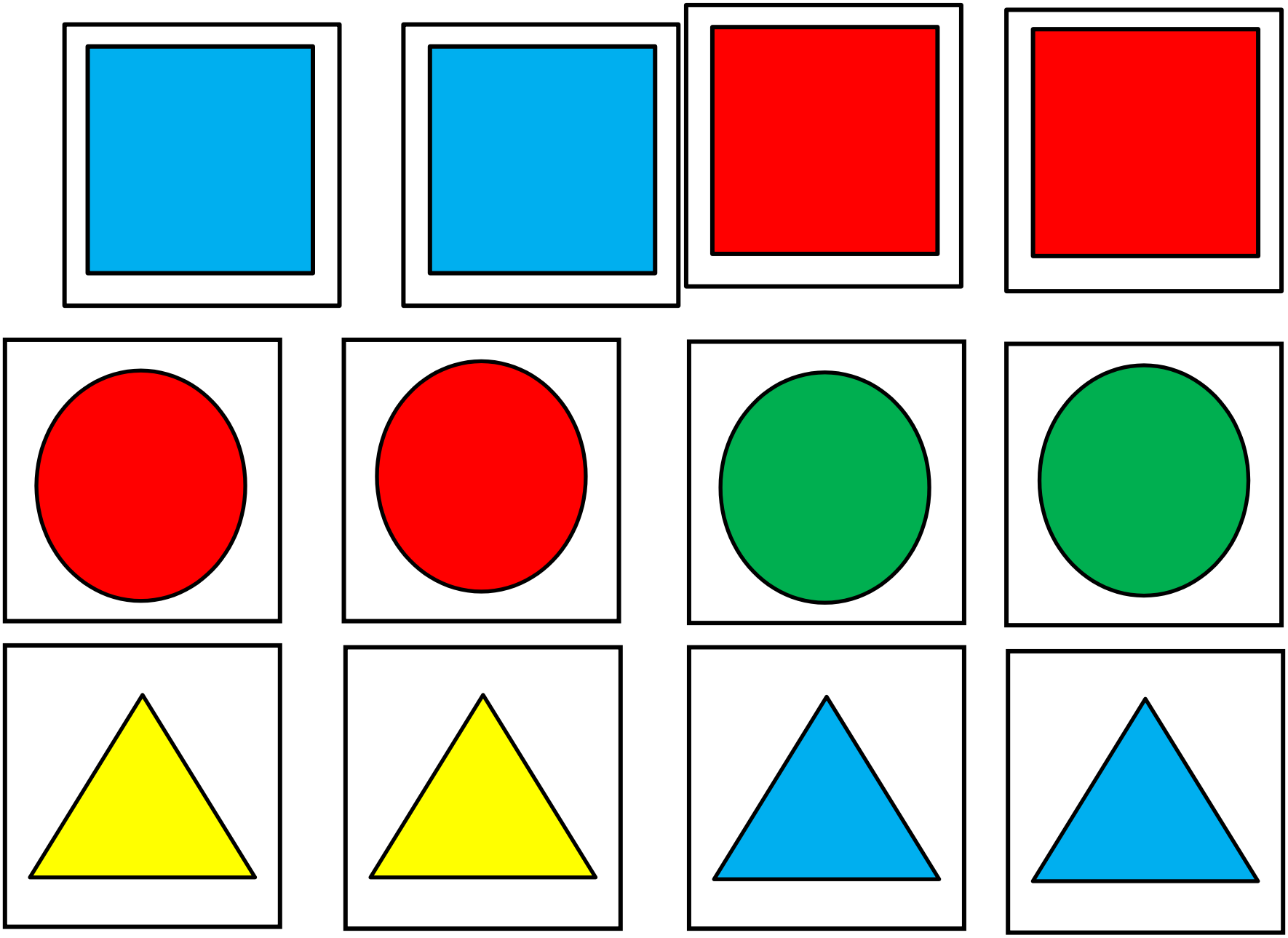

¿QUÉ NÚMERO FALTA?

¿1 2 3?

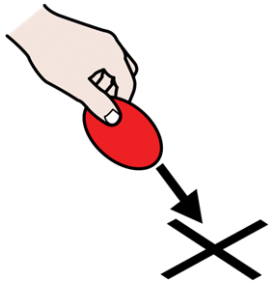	1 2 3	1 ? 3
PONER	LOS NÚMEROS	QUE FALTAN

VELCRO CON NÚMEROS

VELCRO CON NÚMEROS

VELCRO CON NÚMEROS

CC BY SA

1	2	velcro	4	velcro

6	velcro	8	velcro	10

11	velcro	velcro	14	velcro

16	velcro	18	velcro	20

3 5 7 9 12

13 15 17 19

CC BY SA

RESTAS

$$\begin{array}{r} 8 \\ -\ 2 \\ \hline \end{array}$$

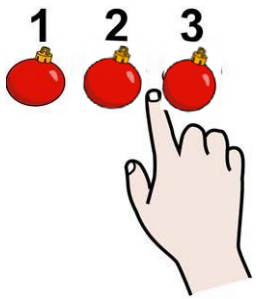	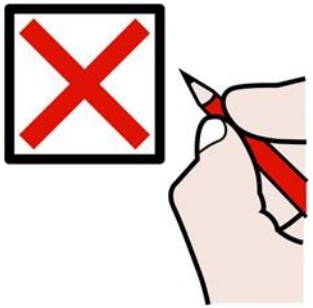	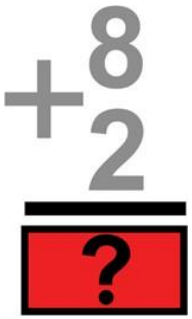
CONTAR	TACHAR	RESULTADO

CC BY SA

9 - 2

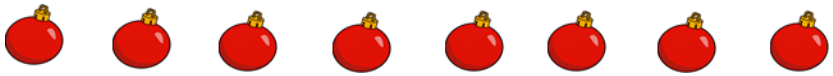

=

8 - 4

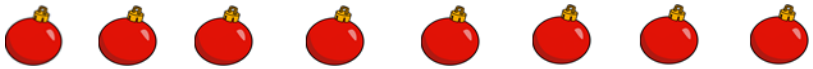

=

9 - 6

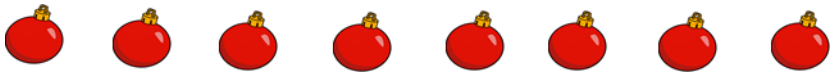

=

7 - 5

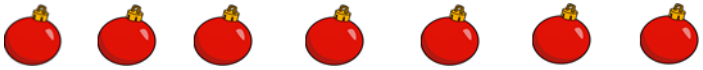

=

VELCRO CON NÚMEROS

VELCRO CON CANTIDADES

4

7

2

3

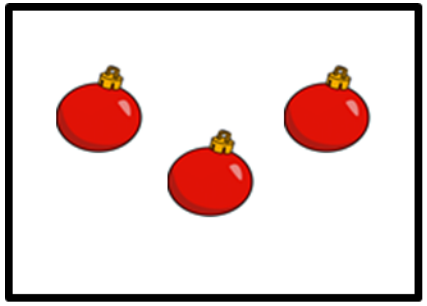

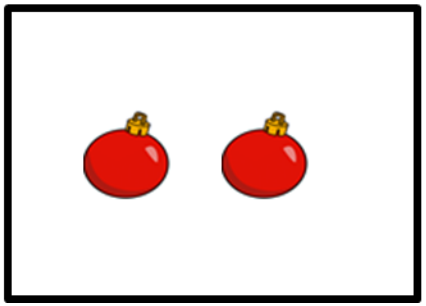

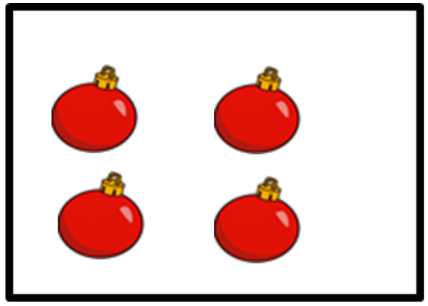

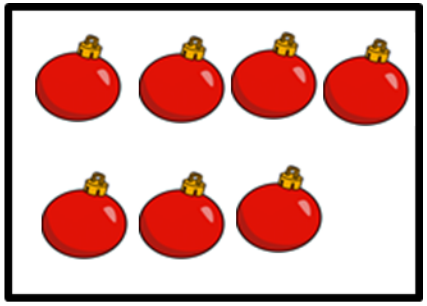